Maple Class 09.02.21: Year 2

Emotional Well-Being:

Taking time for yourself to do something that relaxes you is so important. I personally like to read books set in foreign countries to relax me; it makes me feel like I am having an adventure from my sofa! Today, I would like you to spend some time thinking about what makes you feel relaxed and happy. Maybe you like reading, colouring, artwork, listening or playing music or maybe you like chatting with your family. Whatever it is that you like to do, I would like you to spend some time today doing something that relaxes you. You can send me a picture on Class Dojo if you like as well!

English:

Today we are going to be writing the first section of our report. I would suggest folding your page length ways in half, then drawing a line with your pencil and a ruler to mark out the columns of the newspaper. Today, just work on getting the first column done. Take your time, think carefully about what you are going to write and how to include grammar we have been looking at this week. Use a dictionary to check your spellings if you need to.

Grammar:

Conjunctions, commas in a list, expanded noun phrases, when and if at the start of a sentence, apostrophe of possession or contraction. **Don't forget the basics: capital letters, finger spaces, full stops.**

Maths:

Today we are describing turns. It can be useful to have something concrete to help with this like a plastic toy animal.

Watch these videos to help you:
https://vimeo.com/430109458
https://www.youtube.com/watch?v=k31N4u0YFgY&ab_channel=RedwoodPrimary
https://www.youtube.com/watch?v=eFC46Fb5xvk&ab_channel=MrHaigh-Scott

Expectations:

- Everyone will complete fluency, 1 reasoning and 1 problem solving.
- Some people will complete 2 reasoning and 2 problem solving.
- Few people will complete all the tasks.

Collective Worship:

Who was St. Valentine and what were
some of the stories about him? Around the world, there have been many traditions
and customs that have taken place on or around Valentine's Day. Some customs
have disappeared completely, and some still happen today. Over 100 years ago couples would try and leave gifts at their sweetheart's door without being noticed.
A similar custom that still takes place today in Norfolk is the ritual of Jack Valentine. Legend has it that Jack Valentine may knock on your door, but before you manage to open it, Jack disappears, leaving a gift
on your doorstep. The practise of leaving presents on the doorstep of a neighbour, friend or loved one continues today.

Time to reflect

- Who would you give a gift to and what would you give them?
- Do traditions like this and others (e.g. carol singing), help to show care and concern for our community?

Reflection (Prayer)

(Dear God)

We are thankful for stories, traditions and customs that help us to reflect on positive and important human qualities. At this time of year when we think about love, let us show our love, care and concern for our friends, families and communities. *(Amen)*

Internet Safety Day:

There is a worksheet on sharing things online or in real life. Please complete this. Can you think of why being private is important? Can you make a poem, song, rap or poster explaining why it is important to be private on the internet?

PE:

Please complete this week's Joe Wick's or practice some Just Dance, Go Noodle or Cosmic Yoga.

Work:

Maths:

Fluency:

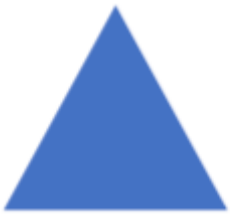

F1)
Draw what this shape would look like after a half turn.

Fluency:

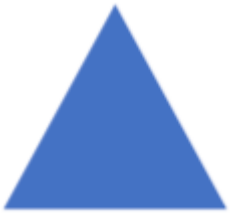

F2)
Draw what this shape would look like after a quarter turn.

Fluency:

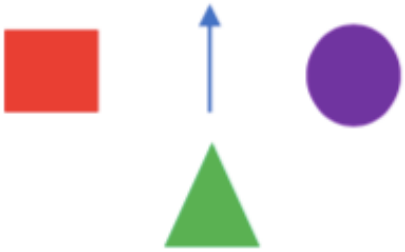

F3)
What shape would the arrow be pointing at after a half turn?

Fluency:

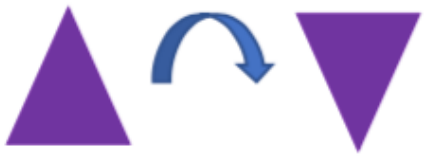

F4)
Describe how the triangle has turned?

The triangle has made a _____ turn.

Fluency:

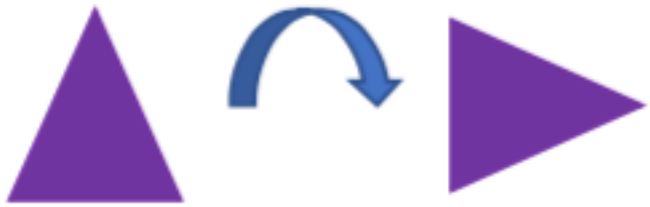

F5)
Describe how the triangle has turned?

The triangle has made a _____ turn.

Reasoning:

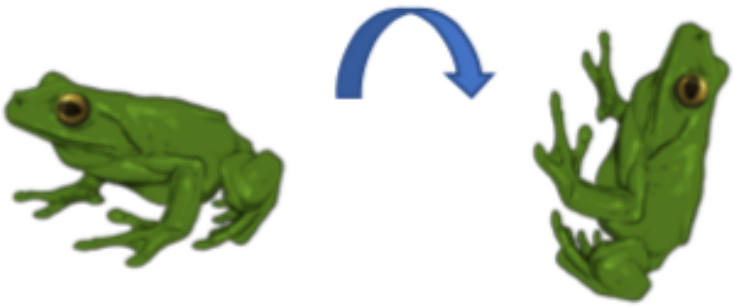

R1)
Joseph thinks that the frog has made a half turn. Is he correct? Explain why.

Reasoning:

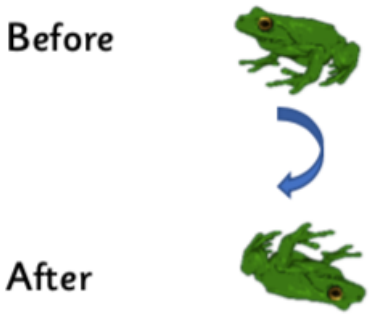

R2)
Riley thinks that the frog has made a quarter turn. Is he correct? Explain why.

Reasoning:

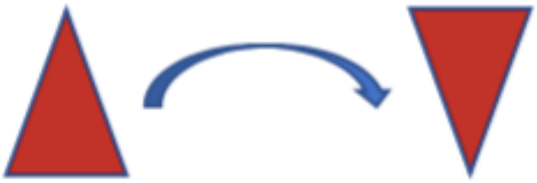

R3)
Joshua thinks that the triangle has made a quarter turn. Is he correct? Explain why.

Problem Solving:

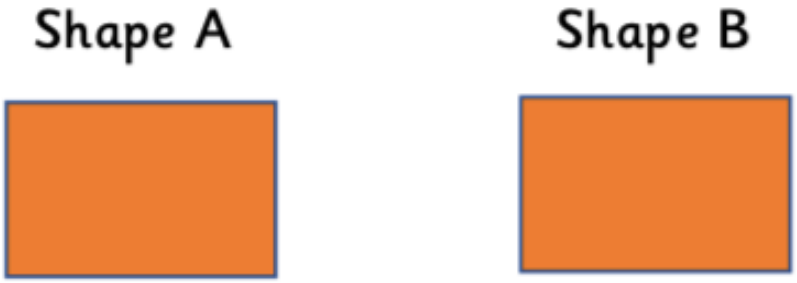

P1)
How many different ways could shape A have turned to get to shape B?

Problem Solving:

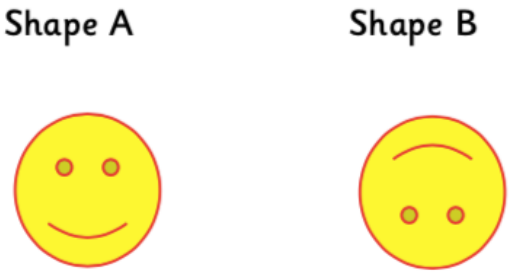

P2)
How many different ways could shape A have turned to get to shape B?

Internet Safety

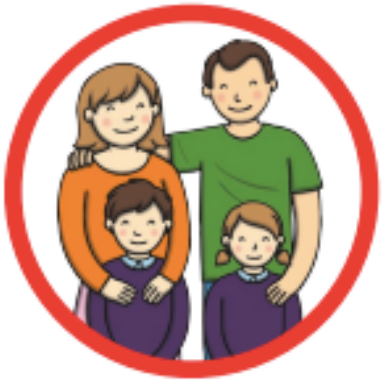

family

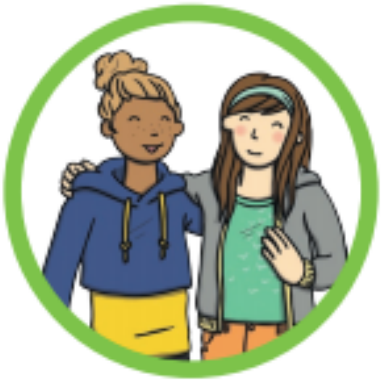

family and friends

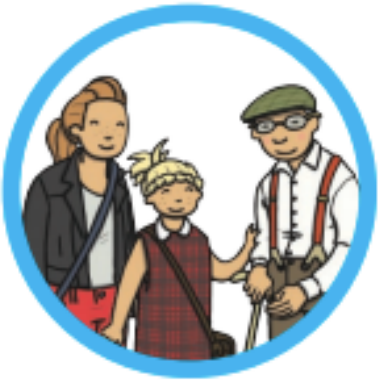

everybody

Circle the items you would give to each group of people using a red, green or blue pencil

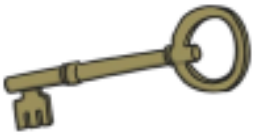

My name

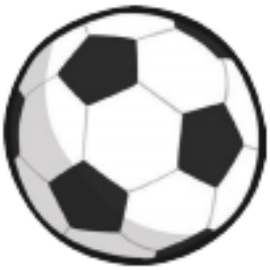

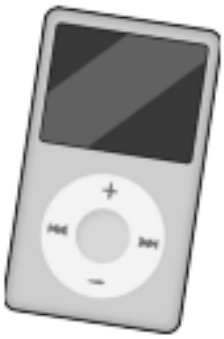

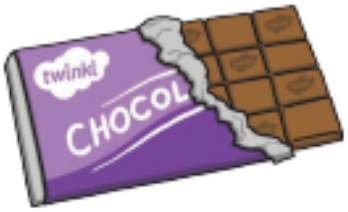

A secret

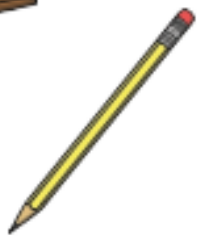

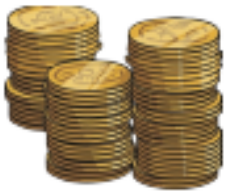

Now circle the items they could give you back, using a yellow pencil.